2D Shapes

1 Identify the hidden shape and explain how you know.

a

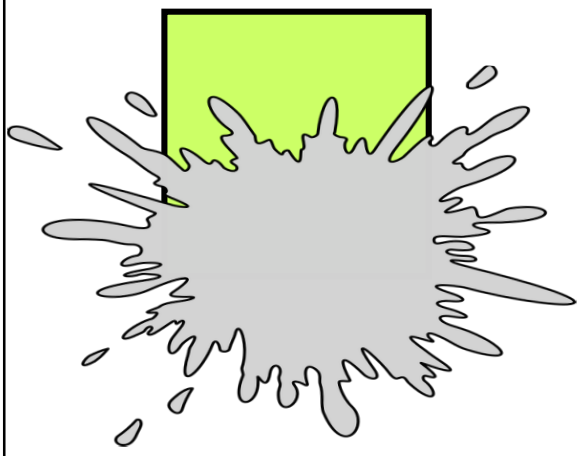

What shape could this be?
Tick (✓) the correct shape.

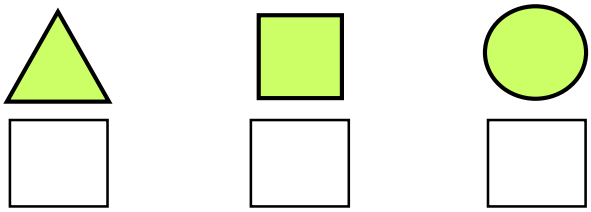

What other shape could it be?

_____

_____

b

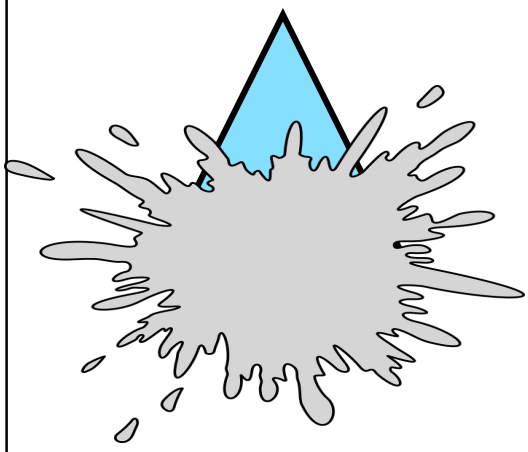

What shape could this be?
Tick (✓) the correct shape.

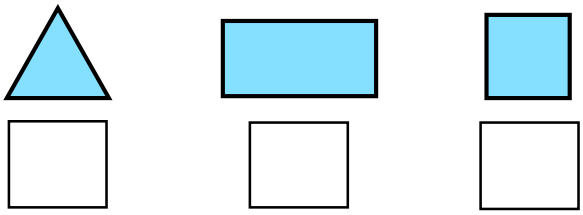

What other shape could it be?

_____

_____

c

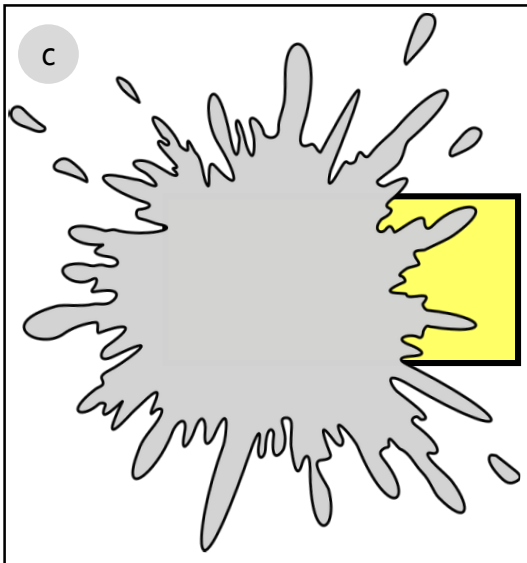

What shape could this be?
Tick (✓) the correct shape.

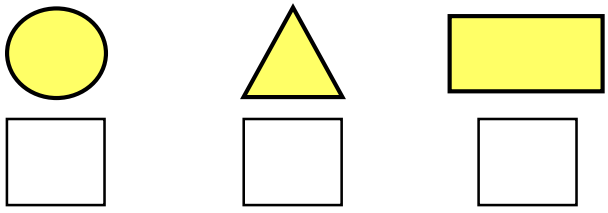

What other shape could it be?

_____

_____

© Primary Stars Education